R.M.S Titanic
Angles of Sinking

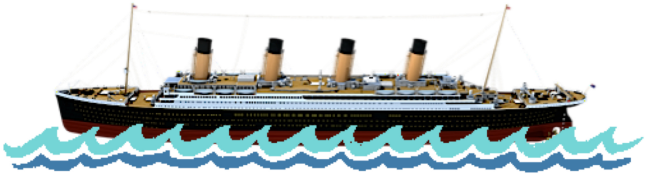

THE ANGLE IS: _____

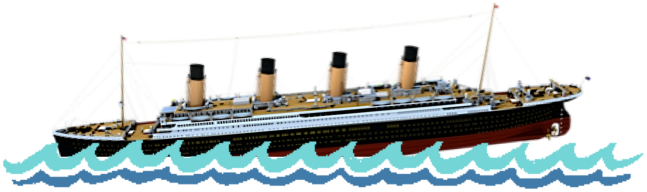

THE ANGLE IS: _____

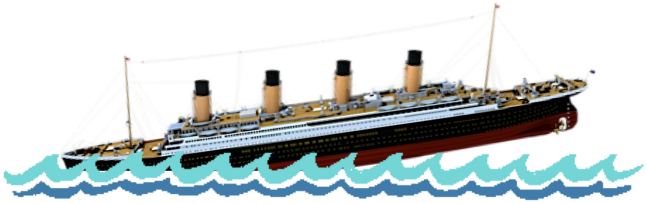

THE ANGLE IS: _____

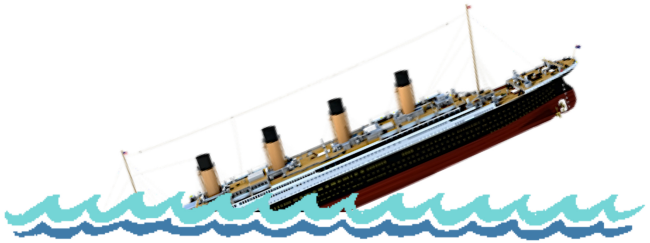

THE ANGLE IS: _____

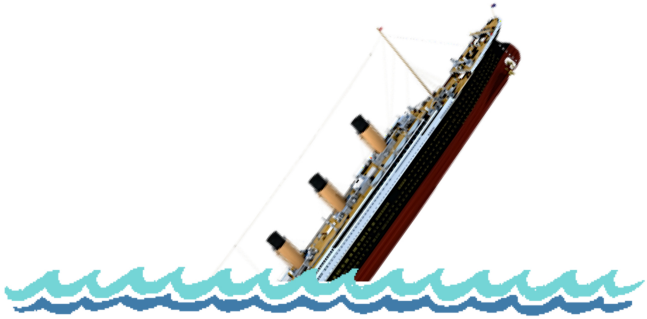

THE ANGLE IS: _____

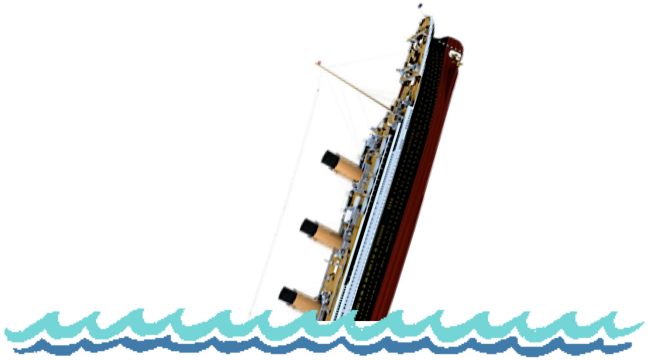

THE ANGLE IS: _____

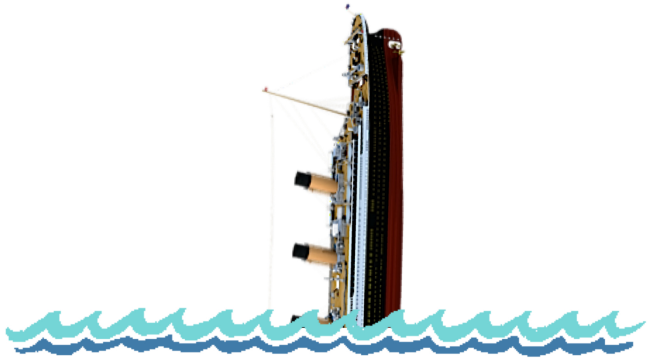

THE ANGLE IS: _____

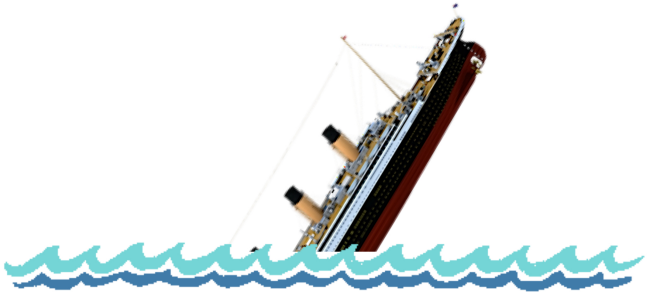

THE ANGLE IS: _____

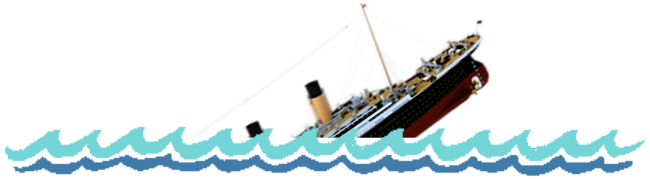

THE ANGLE IS: _____